1. Division mit einem Bruch

Name _____

$$2 : \frac{2}{3} =$$

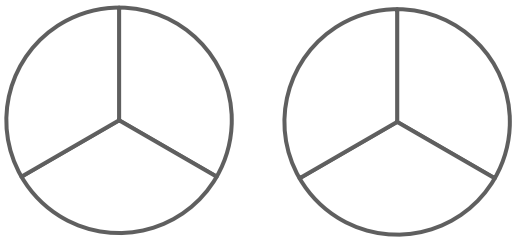

$$3 : \frac{3}{4} =$$

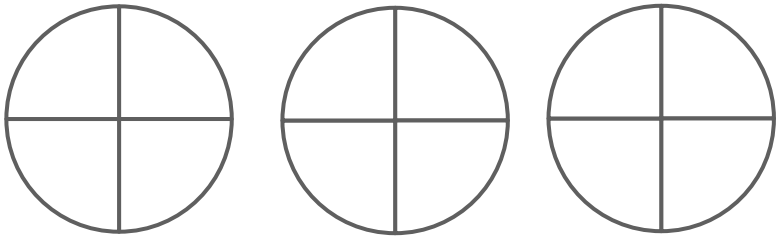

$$4 : \frac{4}{5} =$$

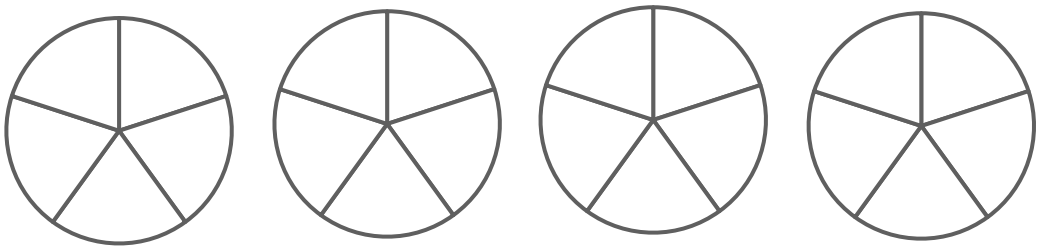

$$5 : \frac{5}{6} =$$

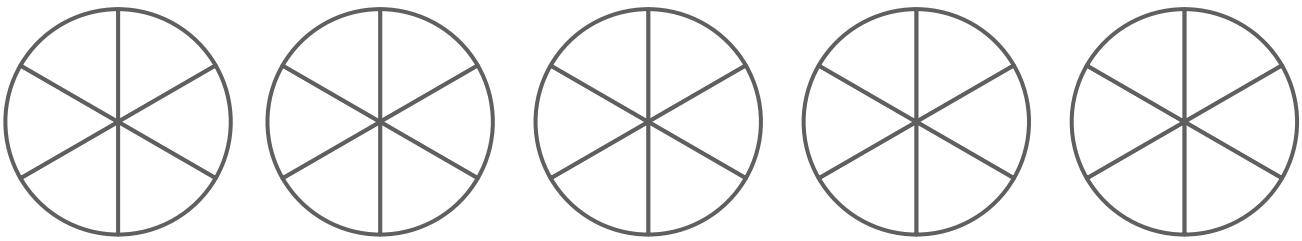